Spring

Maths Activity Booklet

Name: _____

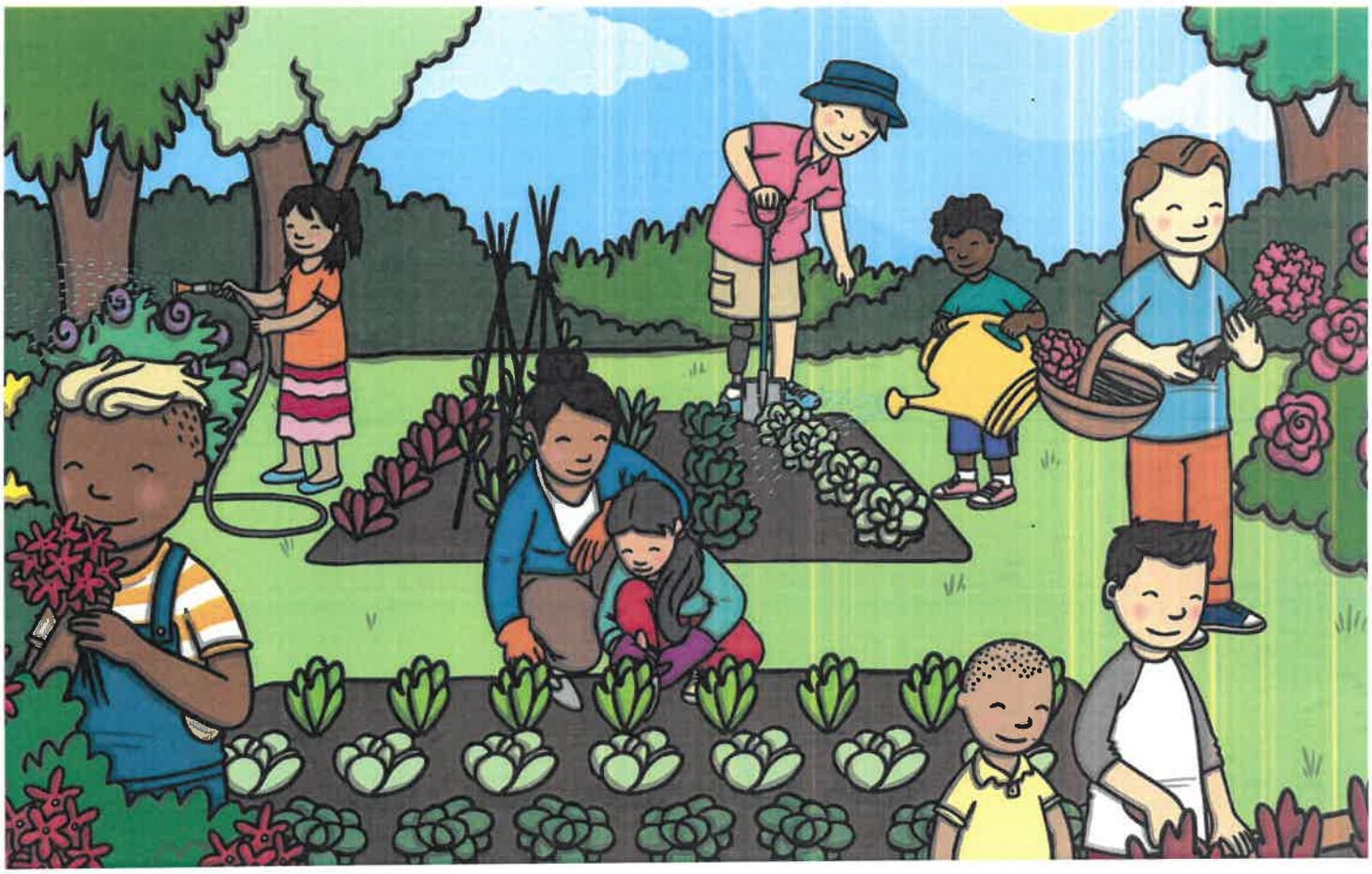

twinkl visit twinkl.com

Addition and Subtraction to 20 Colour by Number

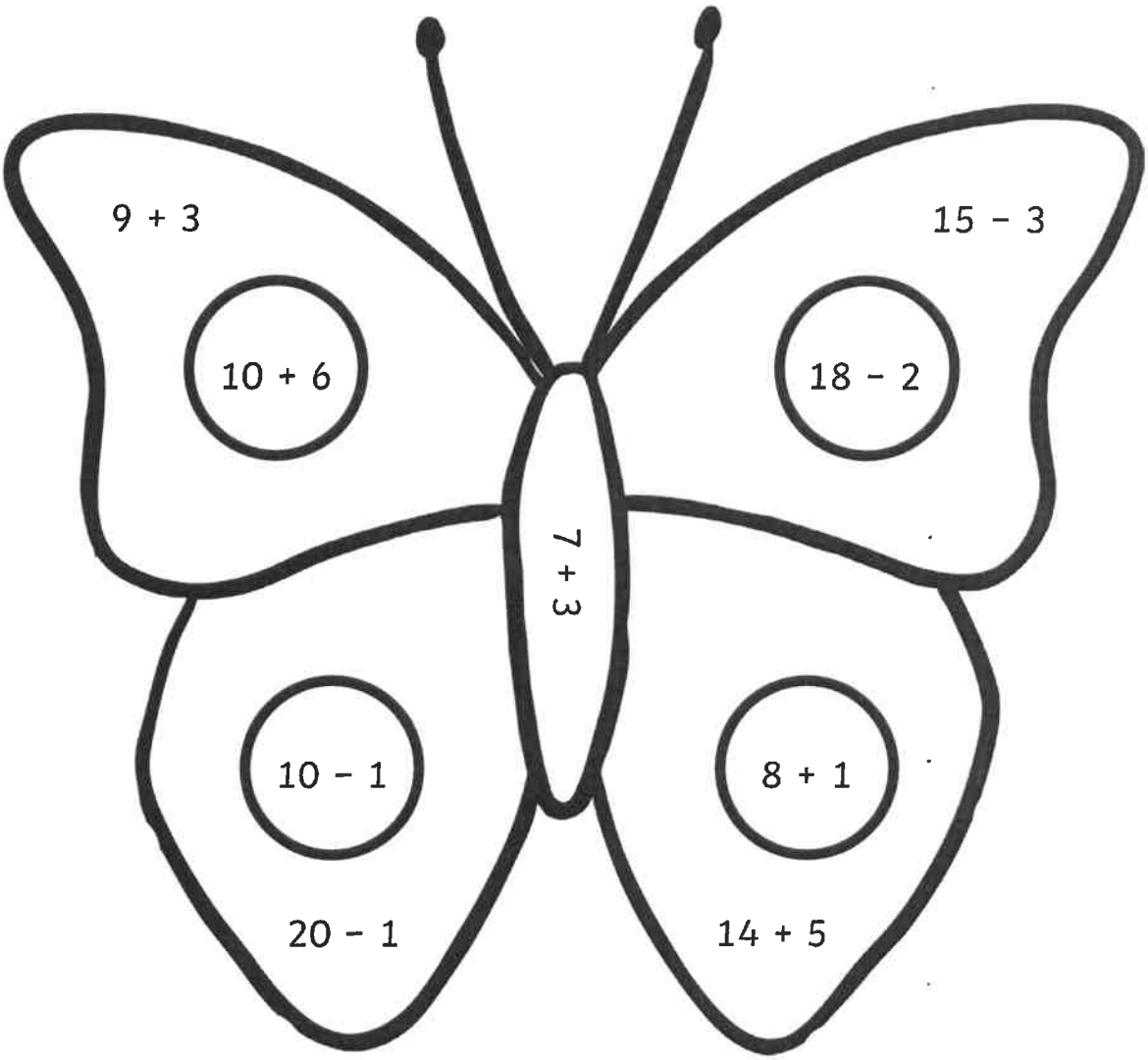

Solve the calculations to colour in this spring picture.

Answer:	**19**	**16**	**12**	**10**	**9**
Colour:	red	yellow	green	brown	blue

visit twinkl.com

Counting in 2s Dot to Dot

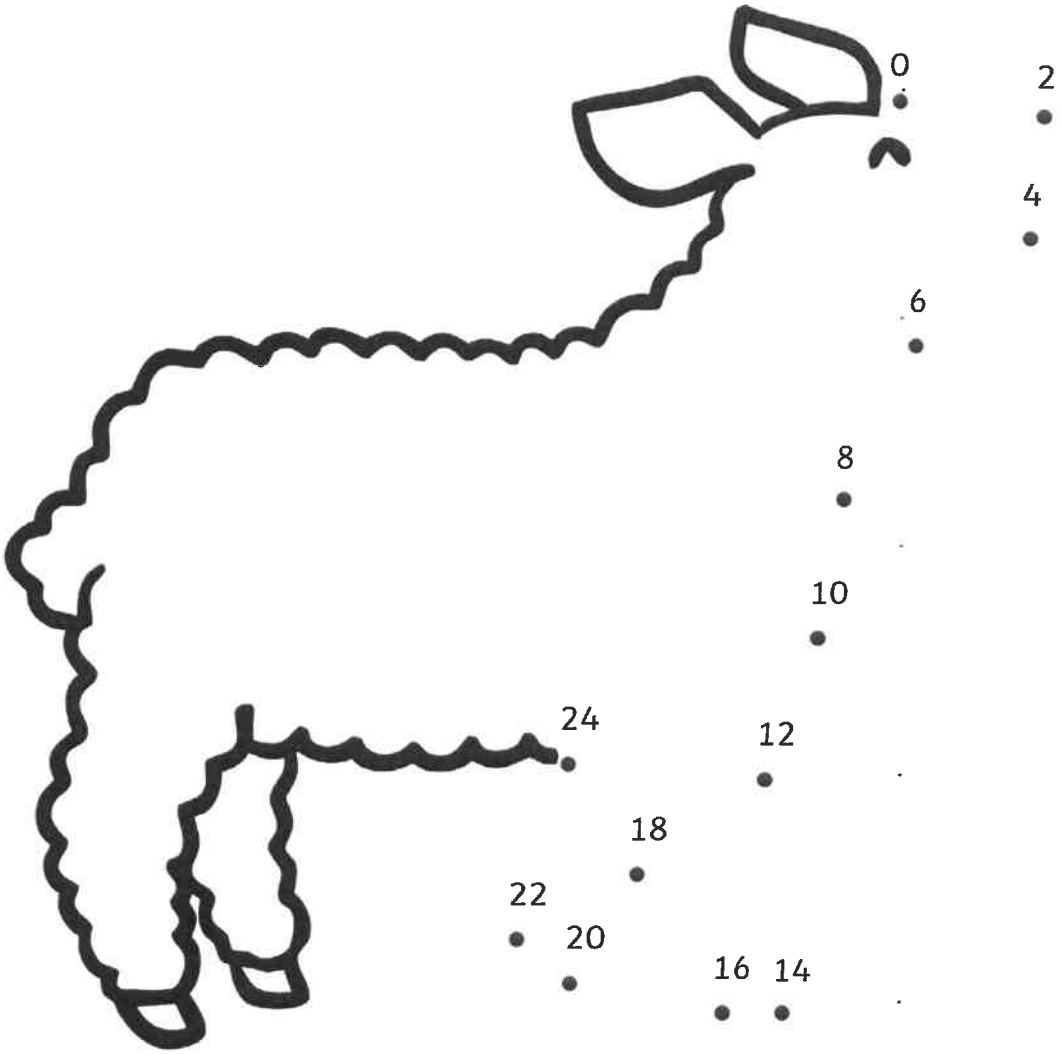

Join the dots to reveal the picture!

visit twinkl.com

Addition and Subtraction to 20 Spring Mosaic

Solve the calculations to reveal the hidden picture. Each answer has a special colour.

yellow = 0 to 8 green = 9 to 15 red = 16 to 20

			10 + 6			
			18 - 2			
	19 - 3	12 + 5	10 – 5	9 + 9	19 – 2	
	10 + 10	17 - 1	4 + 4	18 - 1	9 + 8	
			8 + 8			
			20 - 1			
			15 – 1			
	9 + 4		8 + 3		13 – 3	
		14 – 4	12 – 2	7 + 3		
			1 + 10			

Challenge

The flower has 4 petals. 2 fall off. How many petals are left? Write this problem as a calculation.

visit twinkl.com

I Spy and Count to 20

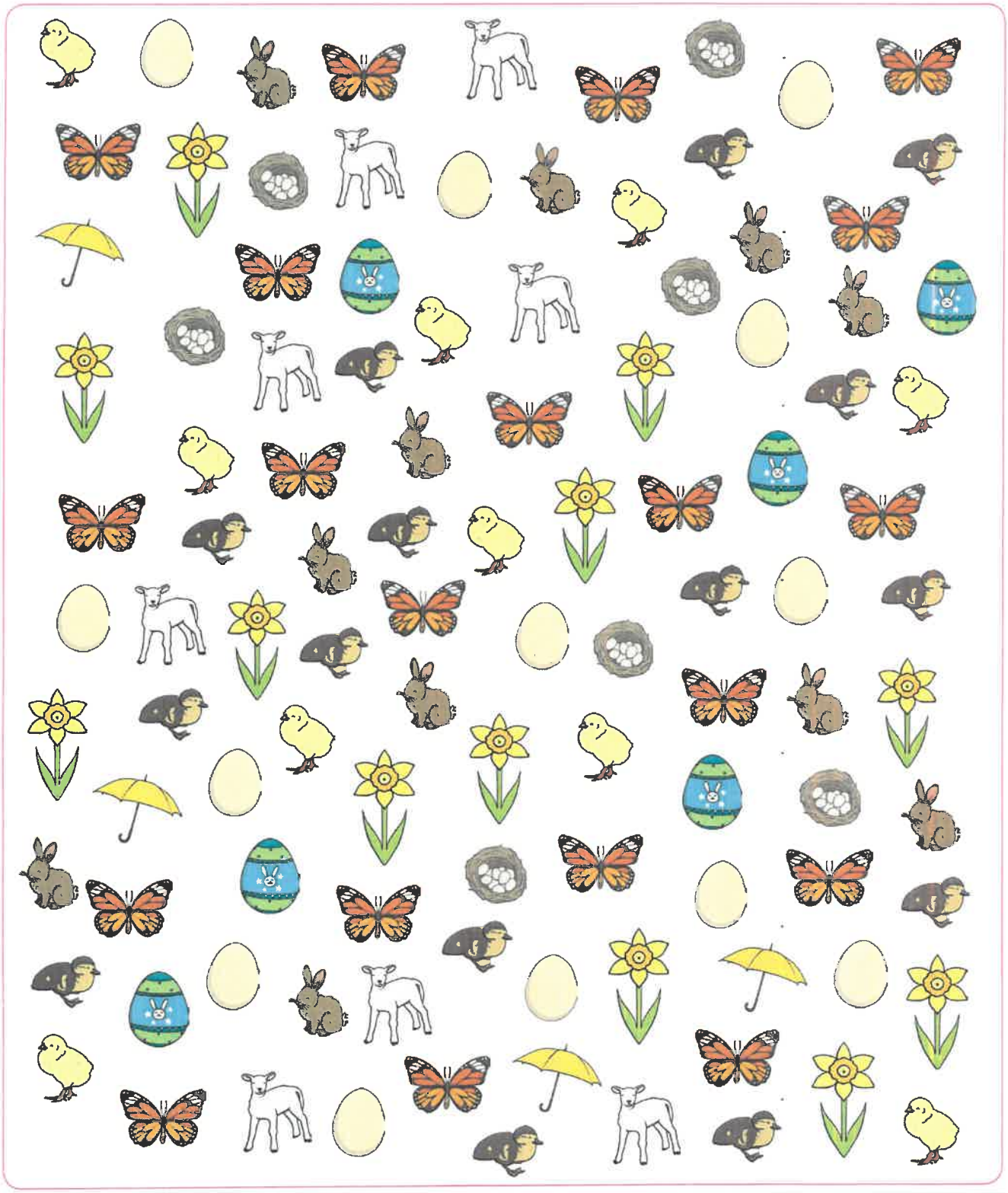

Count the spring objects and write the numeral and number words in the correct boxes.

visit twinkl.com

I Spy and Count to 20

Object	Numeral	Number Word	Object	Numeral	Number Word
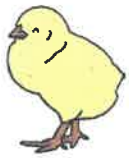			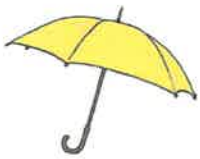		
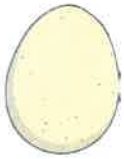			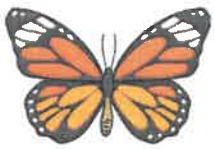		
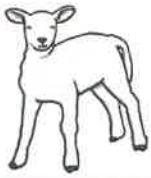			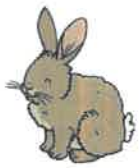		
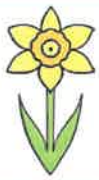			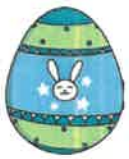		
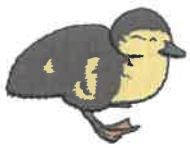			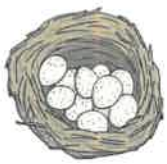		

visit twinkl.com

2D Shape Hunt

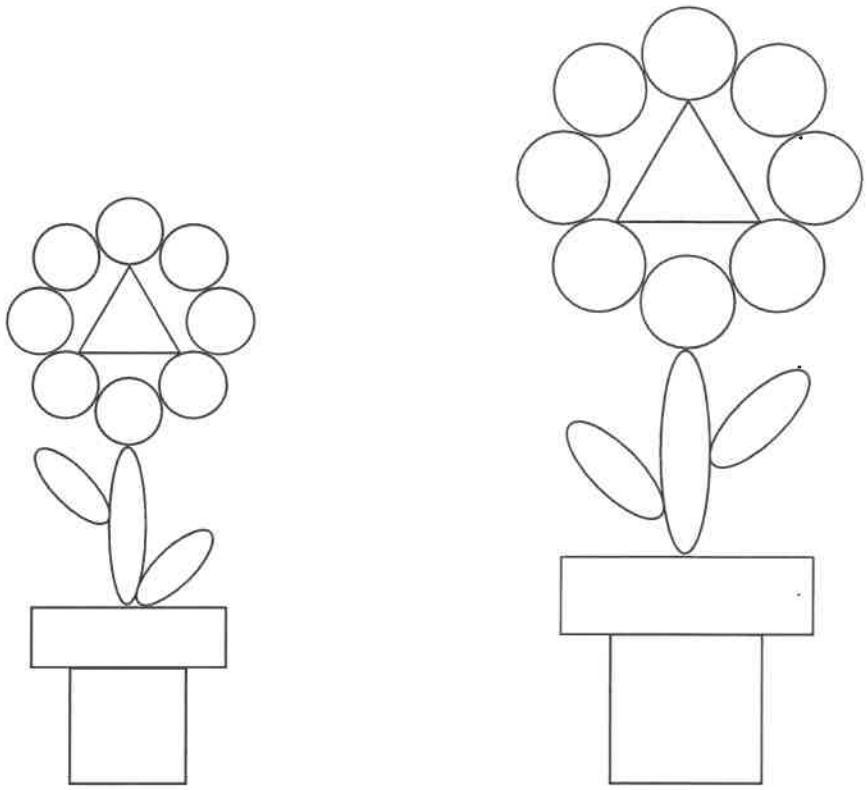

Count and colour the 2D shapes hidden in these spring flowers.

Shape		Colour	How many?
circle		pink	
triangle		yellow	
rectangle		brown	
oval		green	

visit twinkl.com

Number Representations to 20

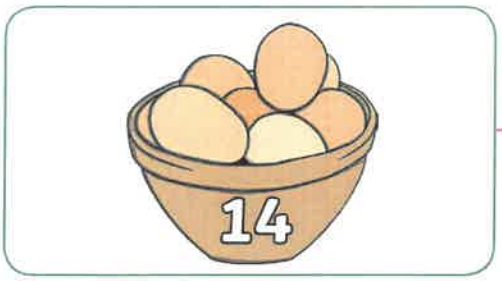

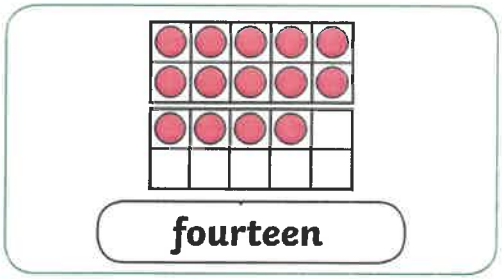

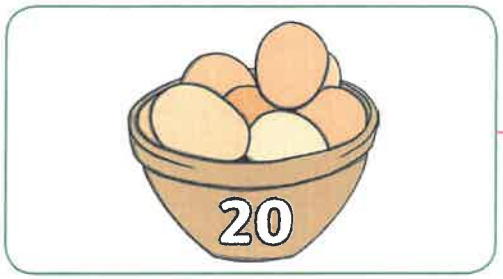

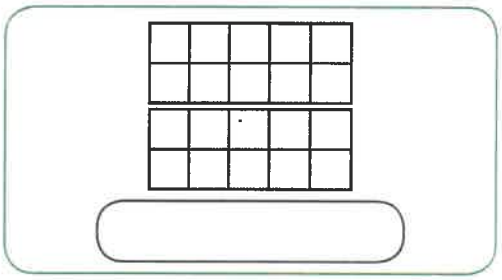

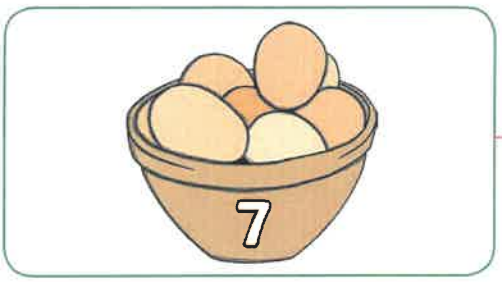

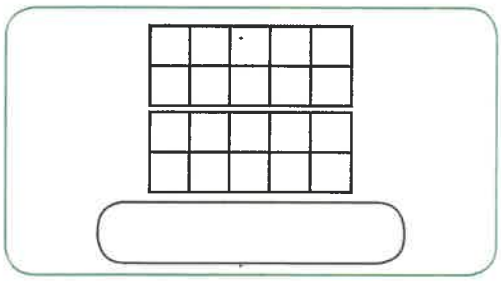

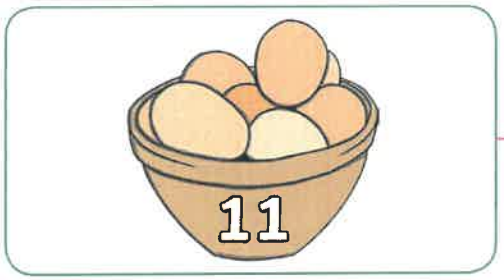

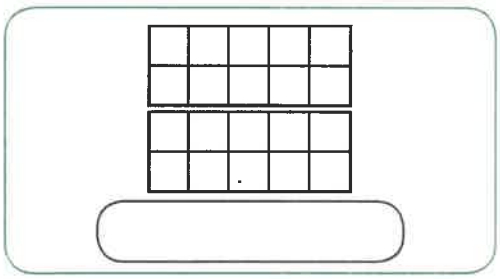

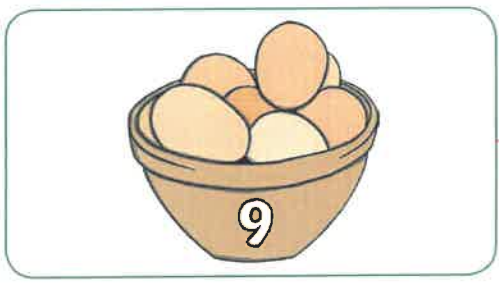

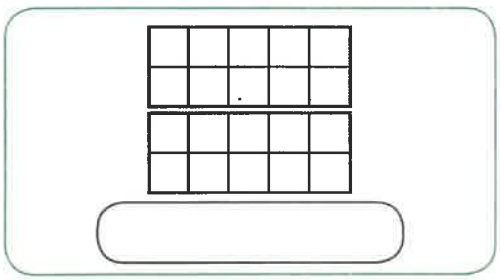

Draw circles in the ten-frames to represent the number on the egg baskets. Write the number in words. The first one has been done for you.

visit twinkl.com

Spring Number Bonds

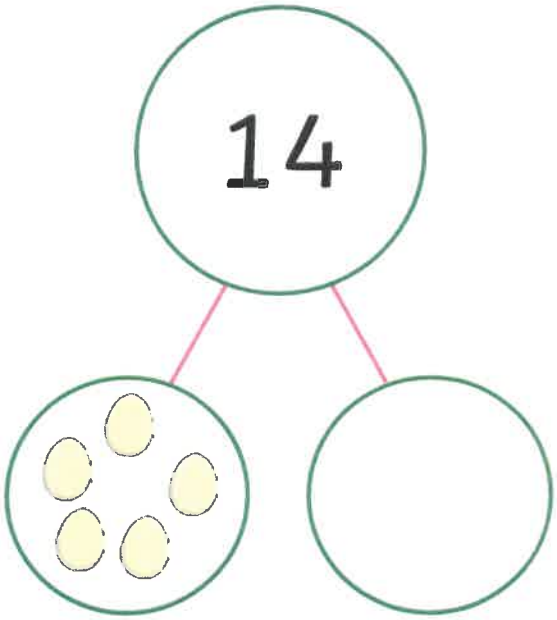

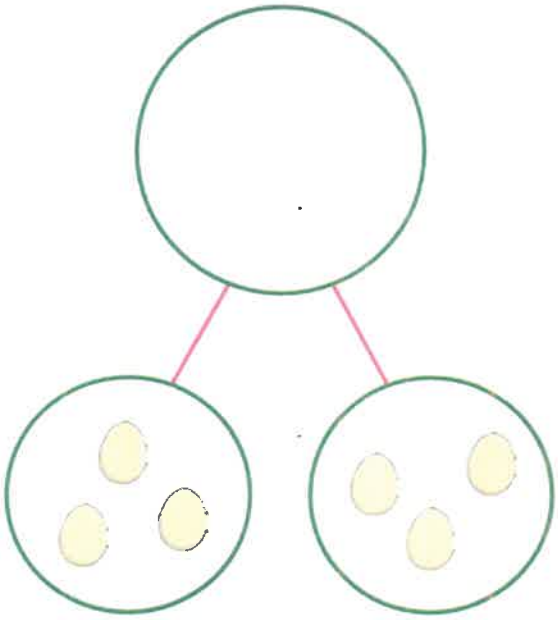

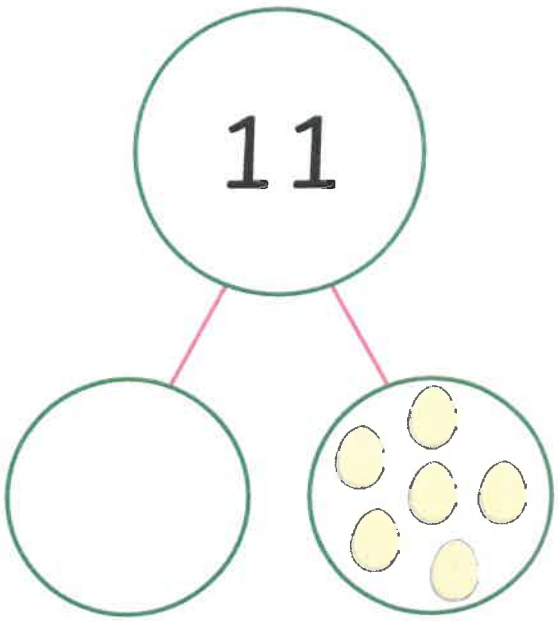

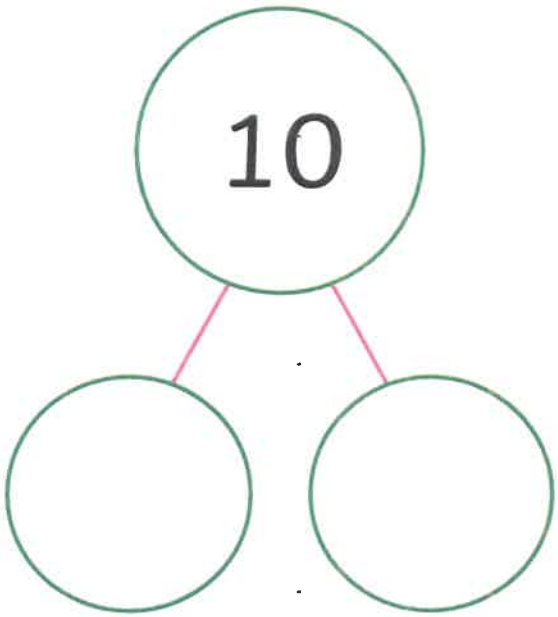

Complete the part-part-whole pictures by writing numbers or drawing the eggs in the empty circles.

visit twinkl.com

Spring Lamb Game

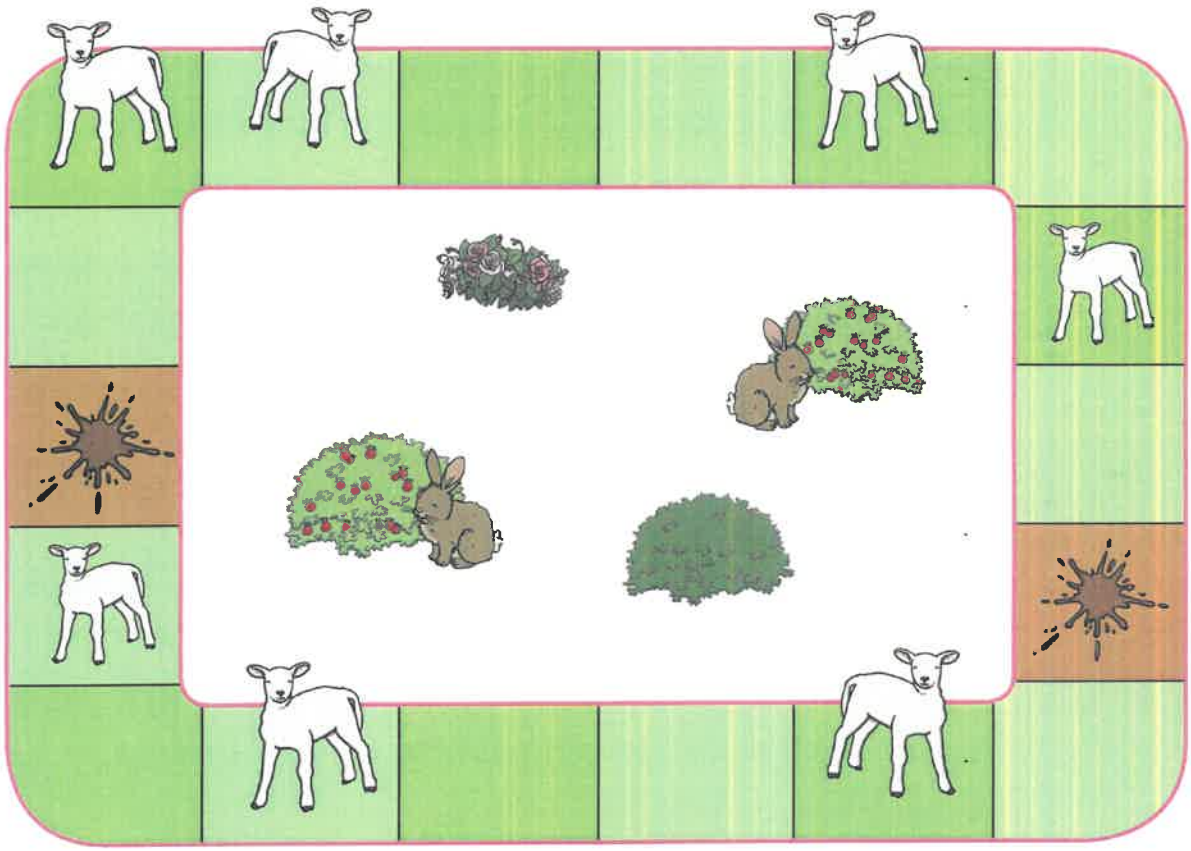

You will need:

- 20 counters
- 1-6 dice
- object to move around the board, e.g. cube or animal counter

Instructions

- Start by placing the object on any **blank** square.
- Take turns to throw the dice and move the object around the board in either direction.
- If you land on a lamb, take a counter.
- If you land on a muddy puddle, put a counter back.
- When all the counters have been taken, the game is over.
- The player with the most counters is the winner.

visit twinkl.com

Measuring Length and Height

Use the words 'shorter' and 'taller' to make these sentences correct.

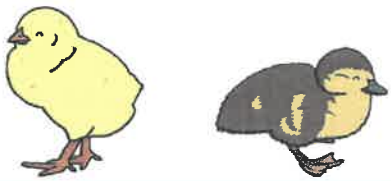

The chick is _____ than the duckling.

The duckling is _____ than the chick.

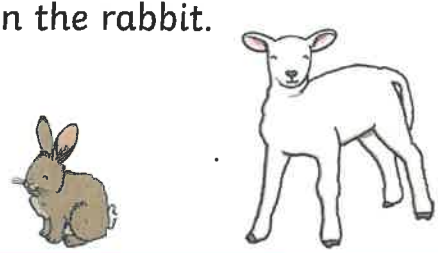

The rabbit is _____ than the lamb.

The lamb is _____ than the rabbit.

Are the sentences true or false? Ring the correct answer.

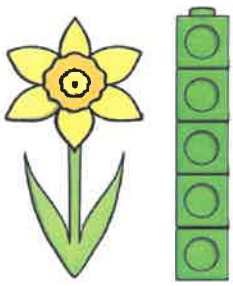

The daffodil is 5 cubes tall.

true false

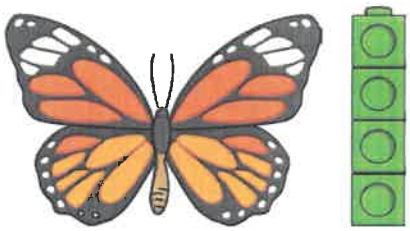

The butterfly is 10 cubes tall.

true false

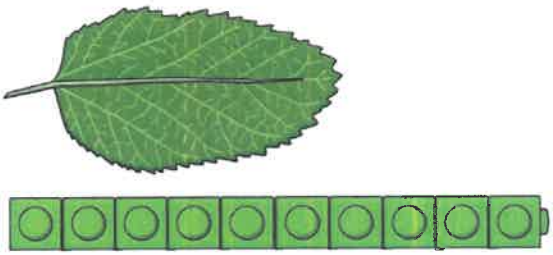

The leaf is 10 cubes long.

true false

visit twinkl.com

Counting in 5s Mazes

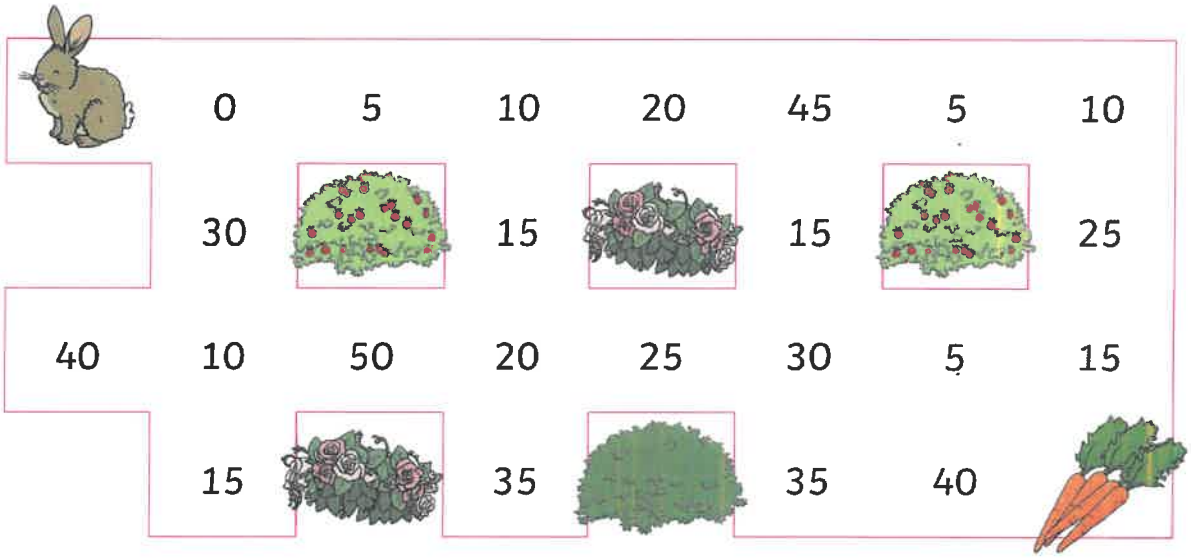

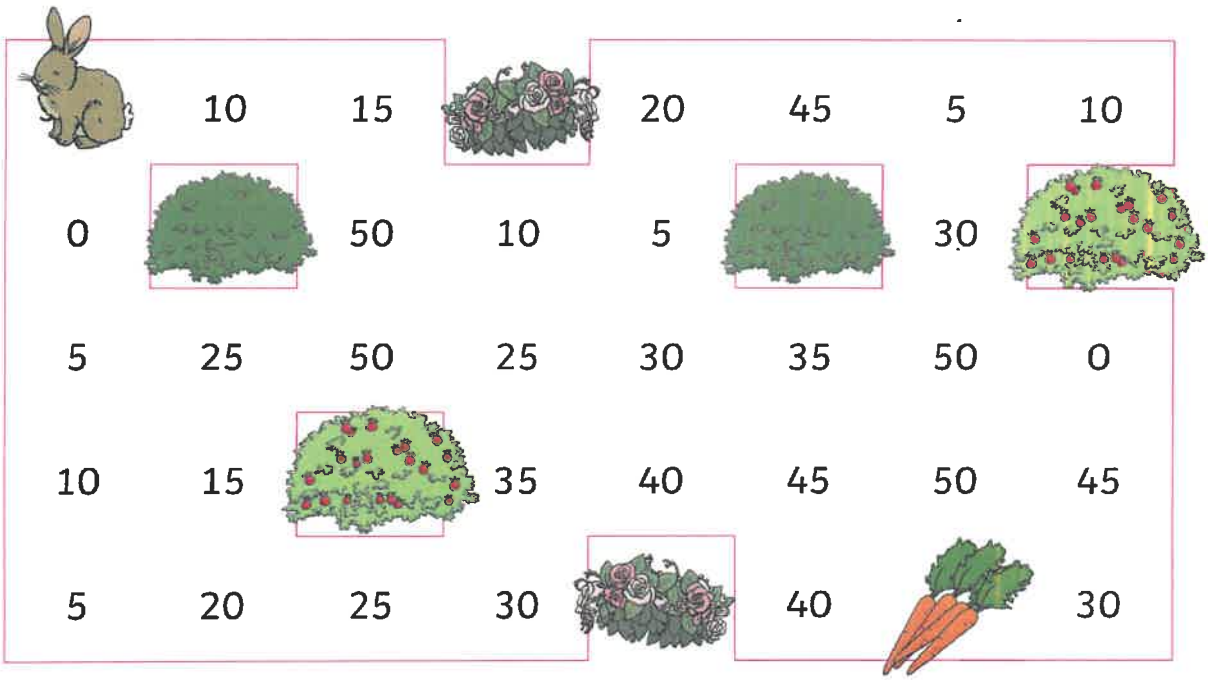

Help the rabbit find the path through the mazes to the carrots by counting on in fives from zero.

Challenge

Complete this sequence.

0 5 [ ] 15 20 [ ] 30 [ ] 40 45 [ ]

visit twinkl.com

Comparing Groups of Objects

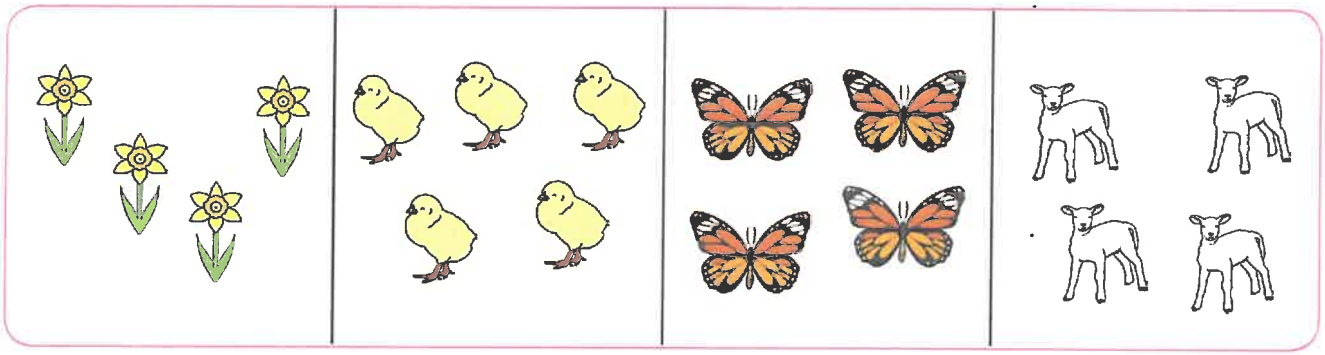

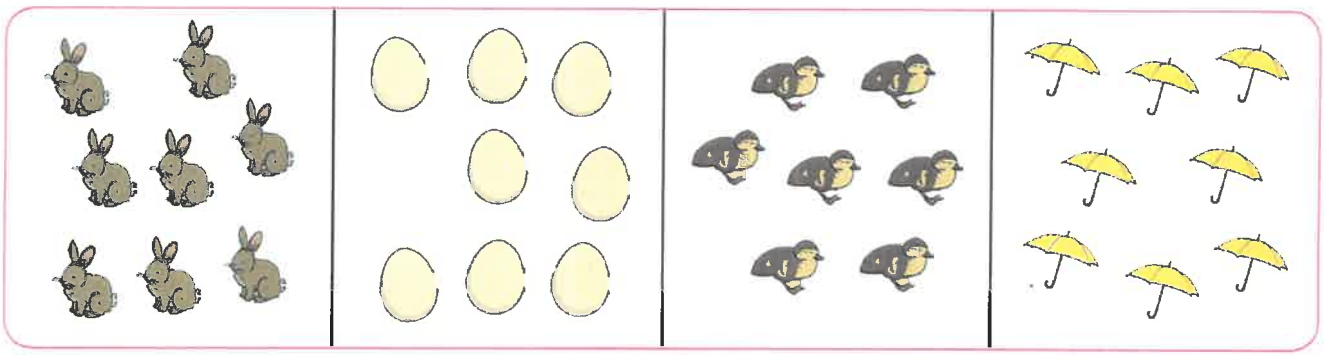

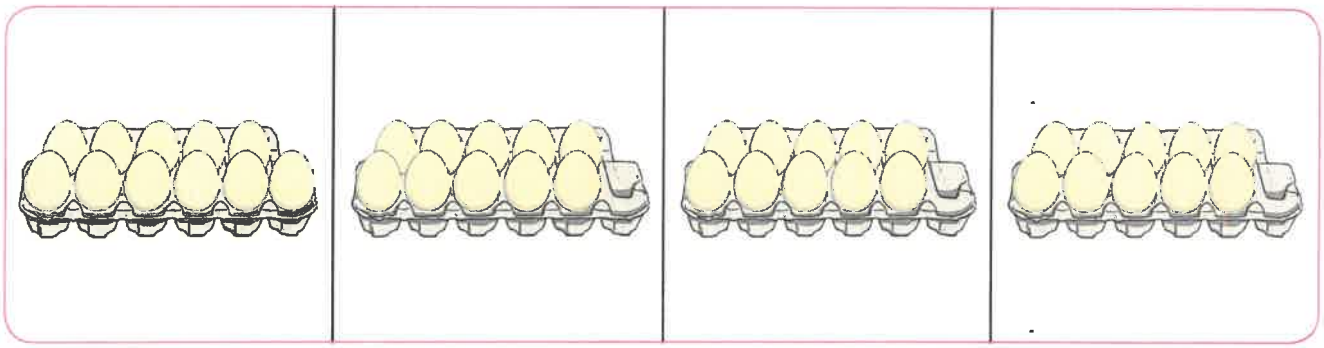

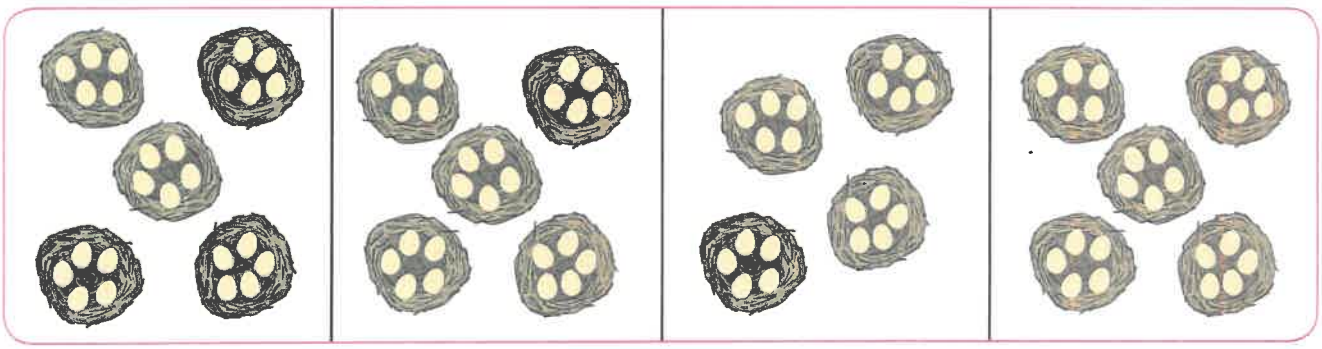

Count the items in each group and circle the odd one out in each row.

visit twinkl.com